NOME: _____ DATA: _____

ÁREA — MEDIDA E UNIDADE DE MEDIDA

1 Observa as figuras.

A

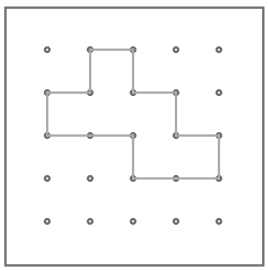

B

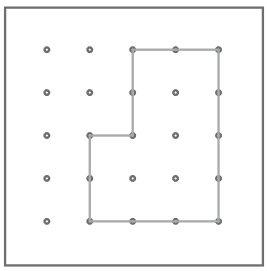

C

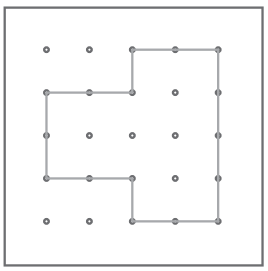

D

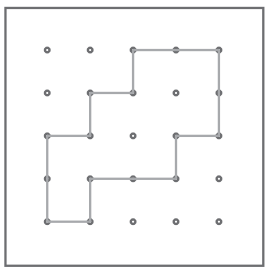

E

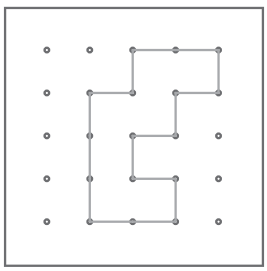

F

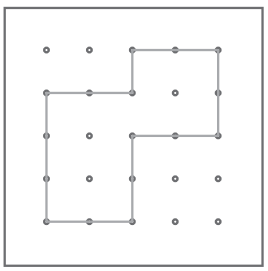

a) Representa no teu geoplano as figuras e regista as suas áreas.

Figura	A	B	C	D	E	F
Área em 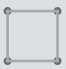						
Área em 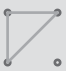						

2 Constrói no teu geoplano três figuras diferentes com a área de 7 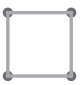 .

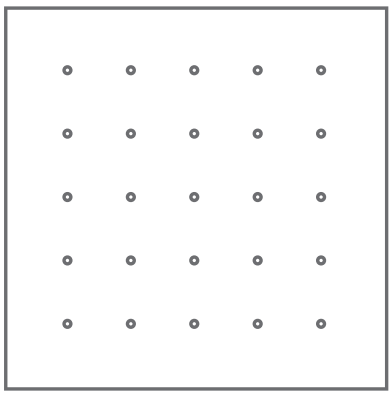

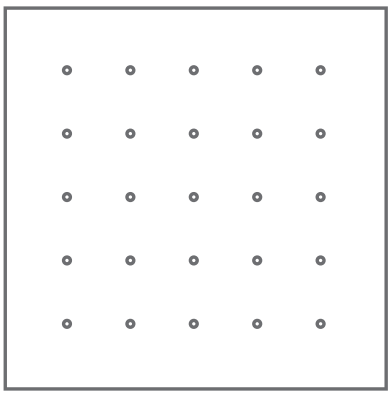

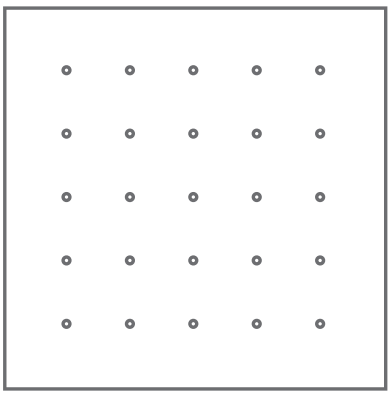