NOME: _____ DATA: _____

GEOPLANO

1 Observa as figuras.

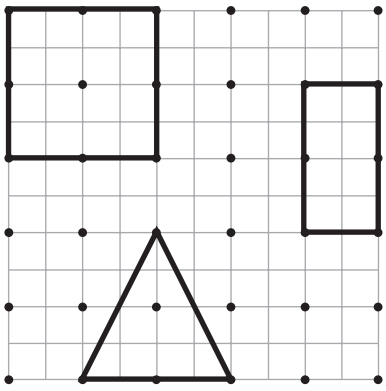

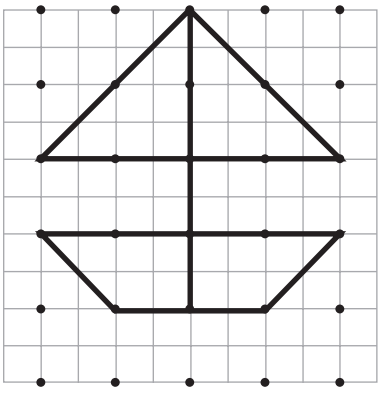

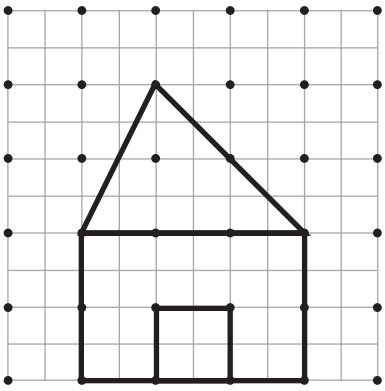

- Representa as figuras anteriores no papel ponteado.

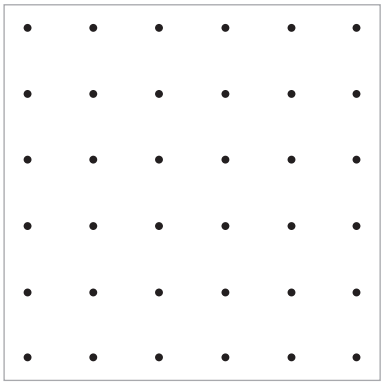

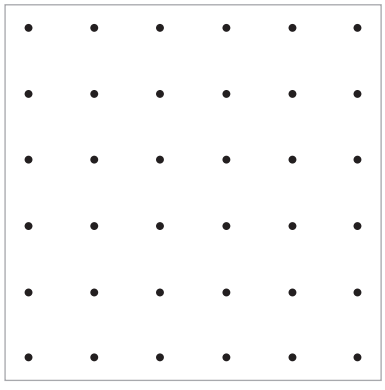

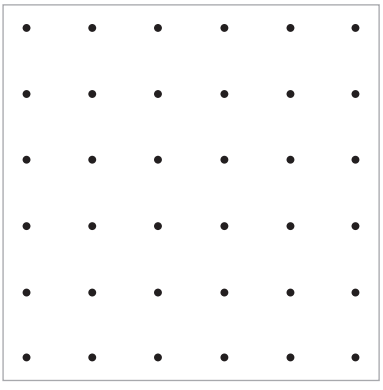

2 Representa as figuras de acordo com as indicações.

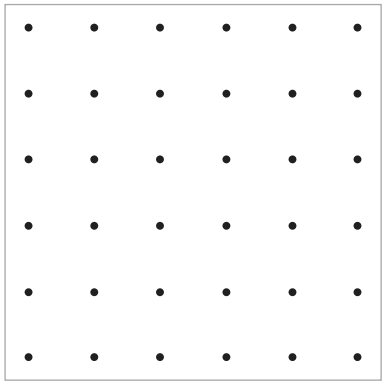

Um triângulo com três pontos no seu interior.

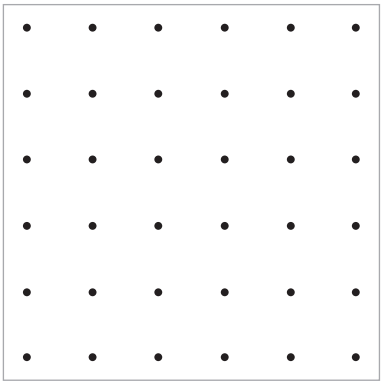

Um quadrado com quatro pontos no seu interior.